Chem 341 • Organic Chemistry I

Lecture Summary 38 • November 30, 2007

Chapter 13 - Nuclear Magnetic Resonance Spectroscopy

Please see the presentation handout for today.

Quiz of the day

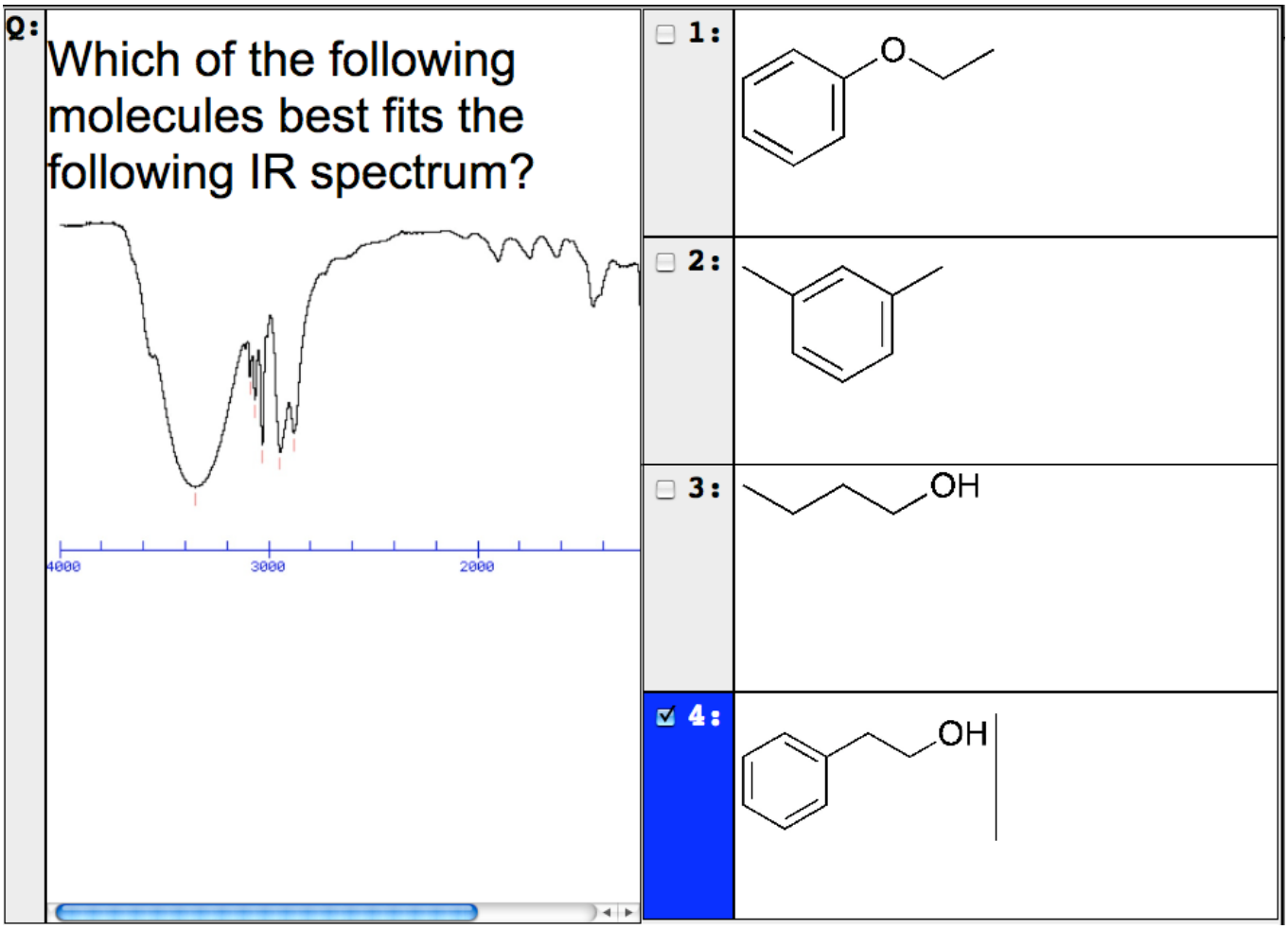